Year 3 Addition and Subtraction problems.

Can you solve these word problems? Show your working.

1.

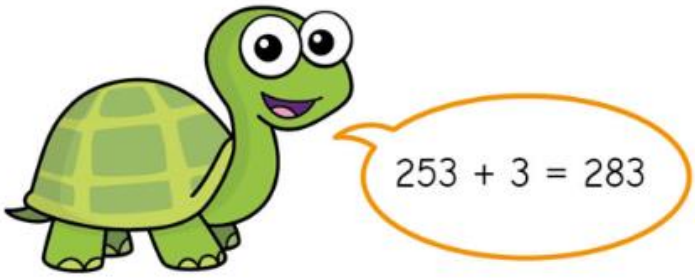

Tiny is working out an addition.

What mistake has Tiny made?

2. Ron makes a 3-digit number using the digit cards.

5	7	9

Ron subtracts 50 from his 3-digit number.

What number could Ron have now?

3. Fill in the missing digits.

452 – _0 = 422

2_3 + 40 = 273

5_5 – 90 = 505

4. Write <, > or = to complete the statements.

976 – 300 ◯ 976 – 500

231 – 200 ◯ 231 + 100

642 – 300 ◯ 42 + 300

5. Brett and Jack are playing a game.

Brett has 213 points.

Jack has 102 more points than Brett.

How many points do they have altogether?

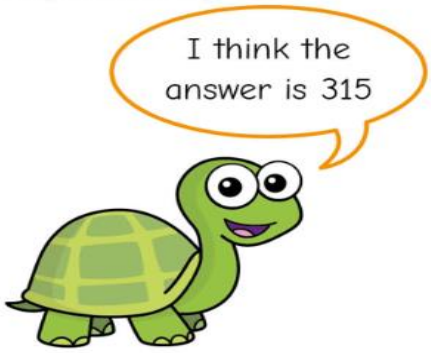

What mistake has Tiny made?

6.

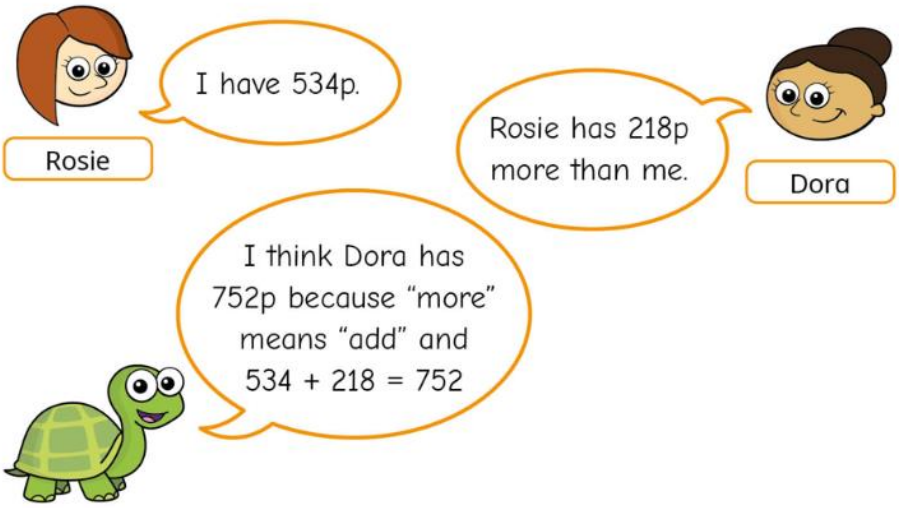

Is Tiny correct?

Explain your answer using a bar model.

7. Work out the subtractions.

a)

		H	**T**	**O**	
		2	6	5	
	–		3	8	

b) 538 – 75

c) 212 cm – 42 cm

d) £413 – £65

8. Work out the additions.

a)

		1	7	5	
	+		7	2	

b)

		3	0	7	
	+		8	4	

c) 35 kg + 239 kg

d) 845 + 72

e) 436 + 85

f) £739 + £68